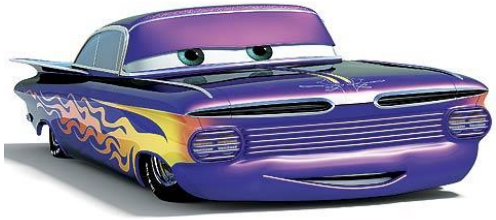
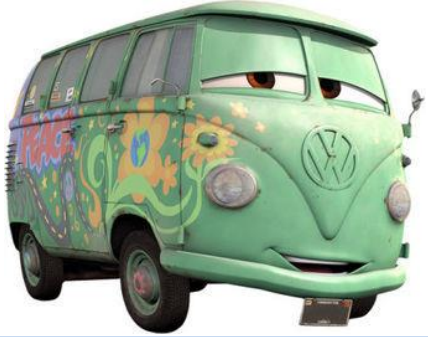
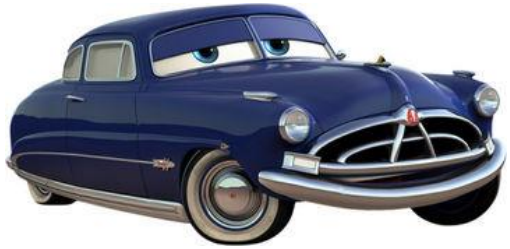

How many cars?

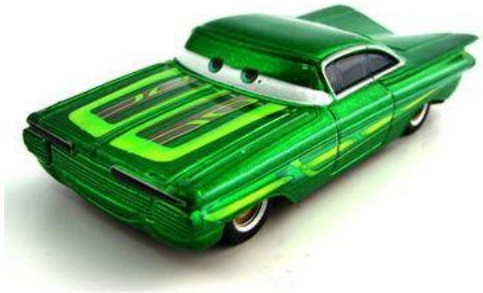
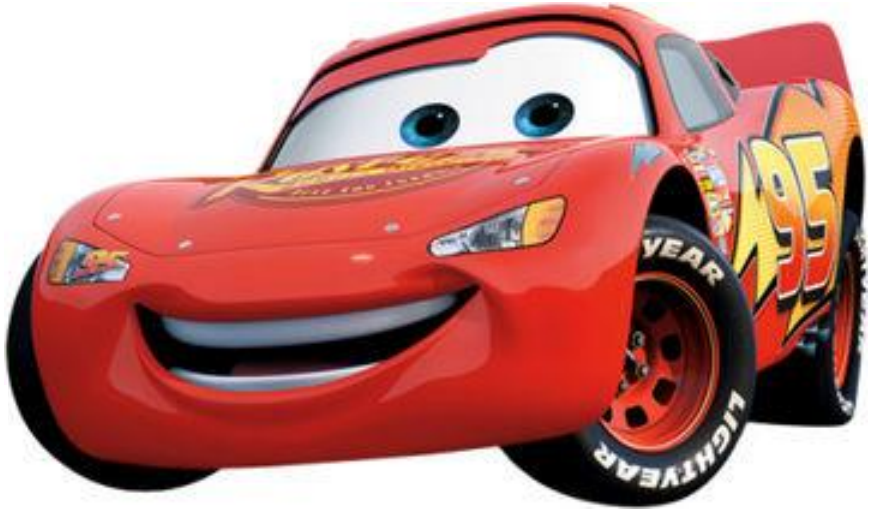

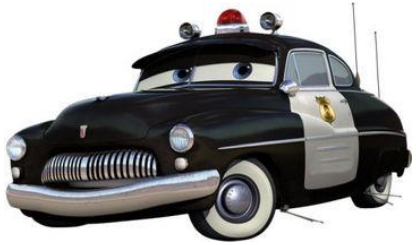
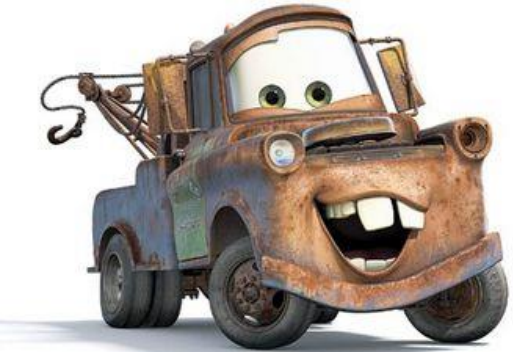

Presentation created by Marie @
© thehomeschooldaily.com

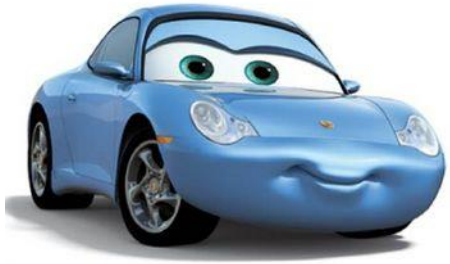

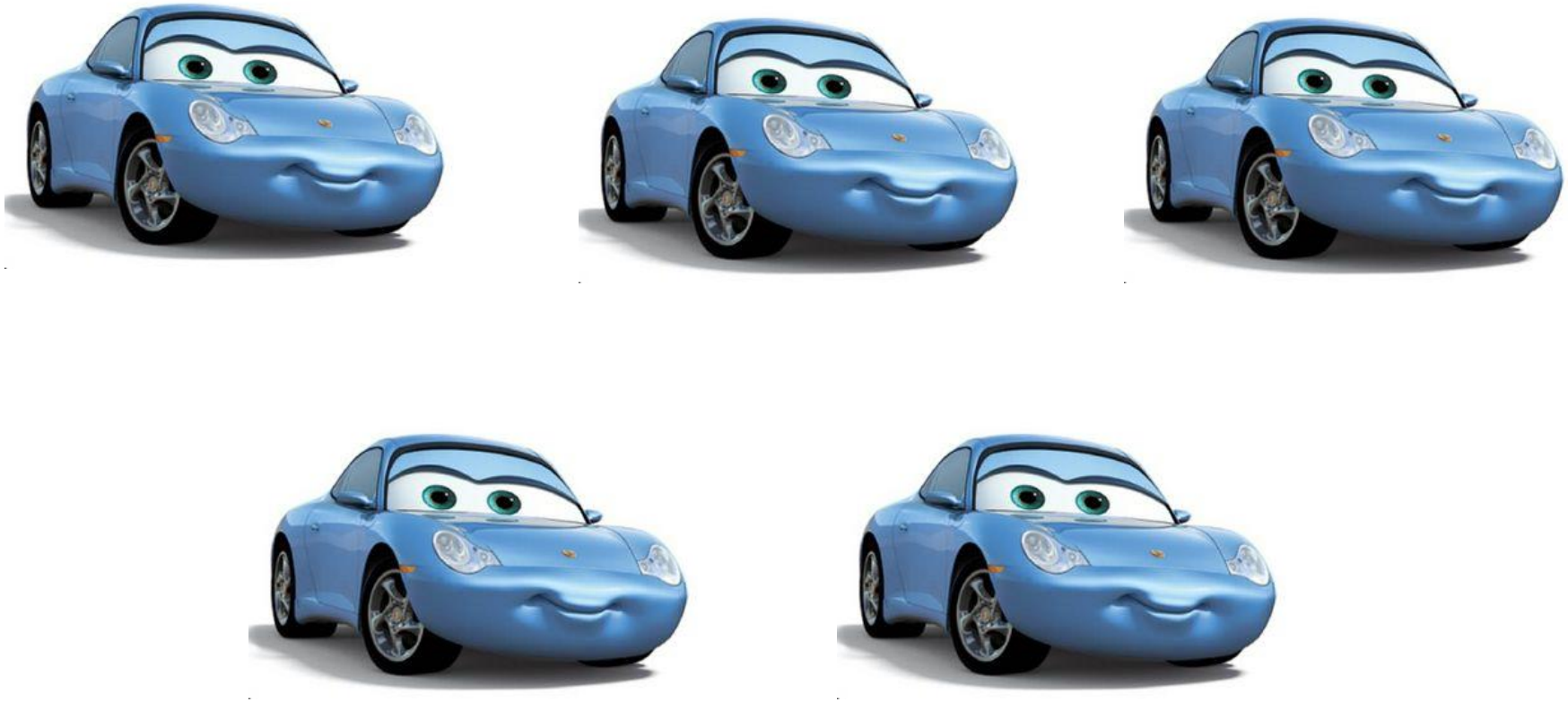

3 4 5

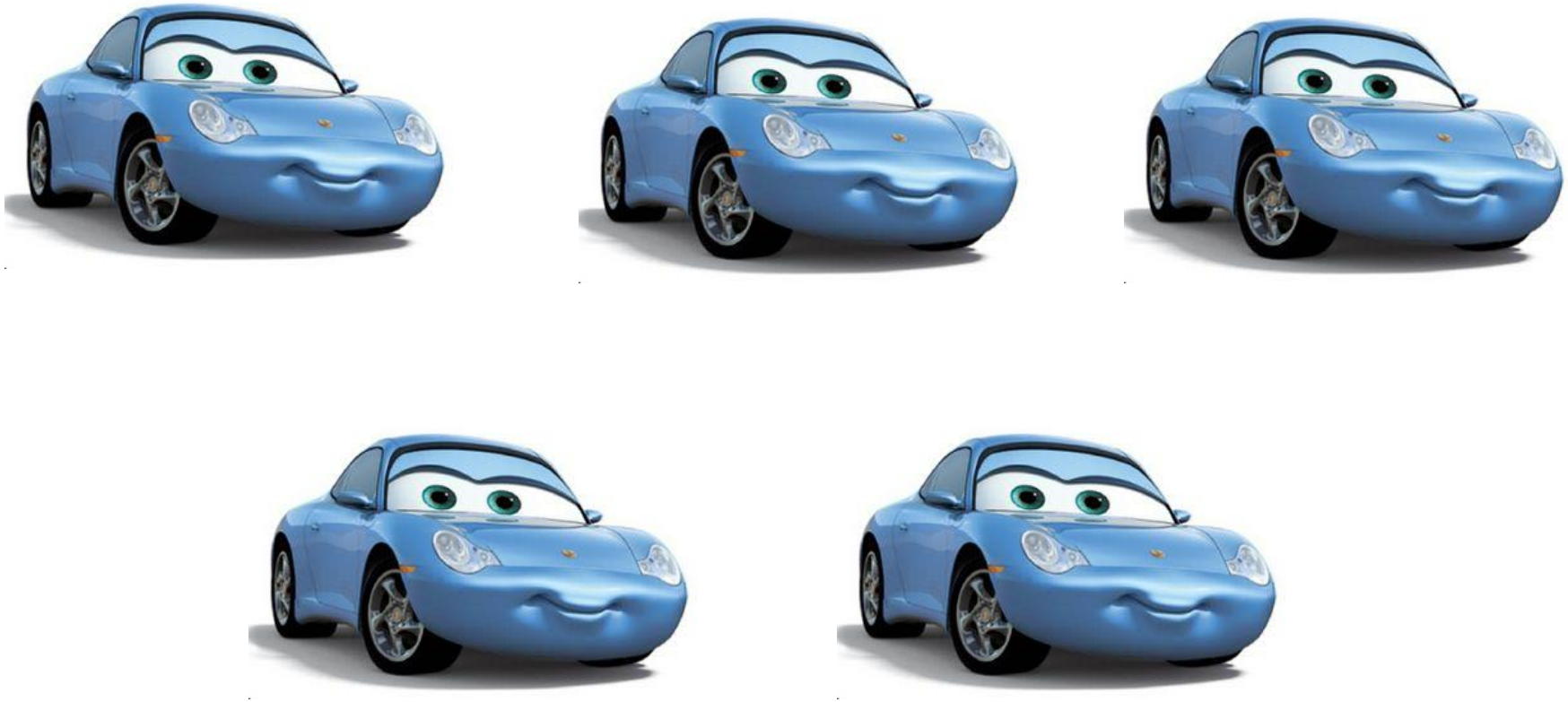

3 4 5

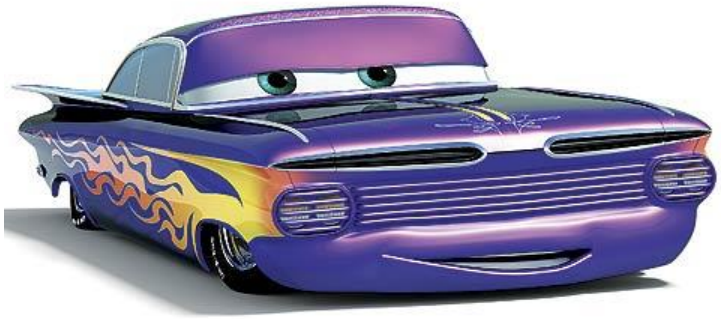

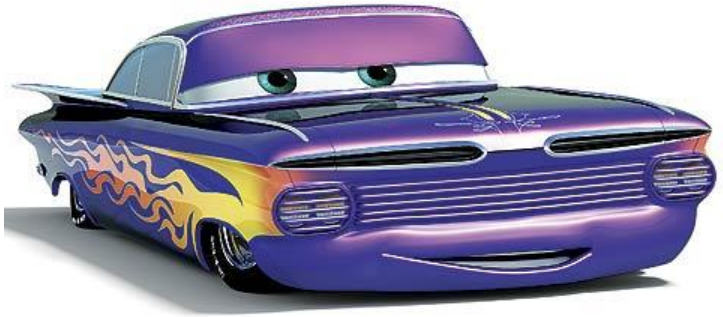

3 2 1

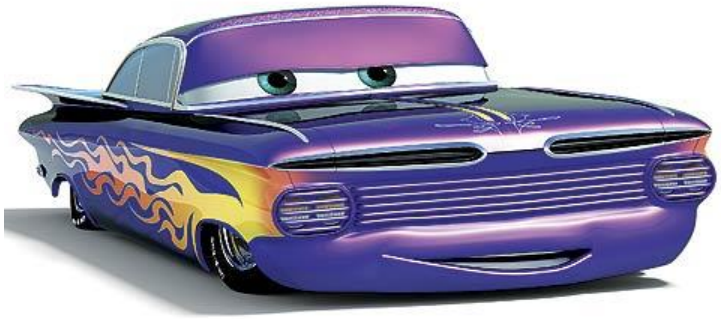

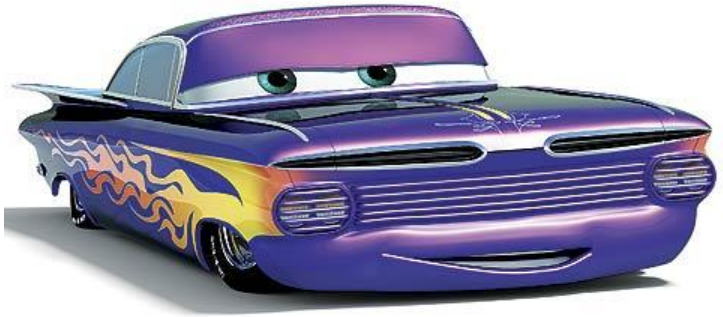

3 2 1

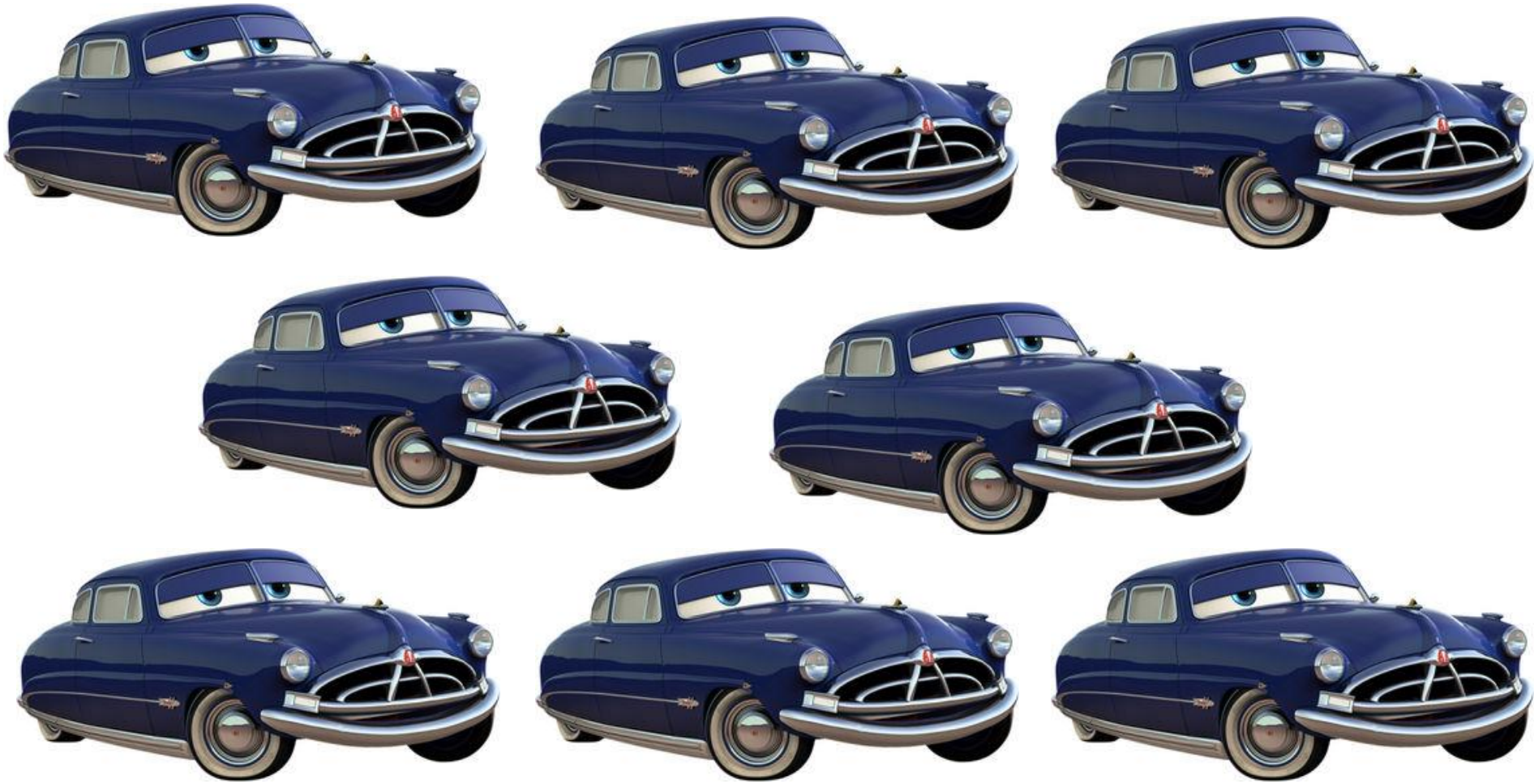

8 9 7

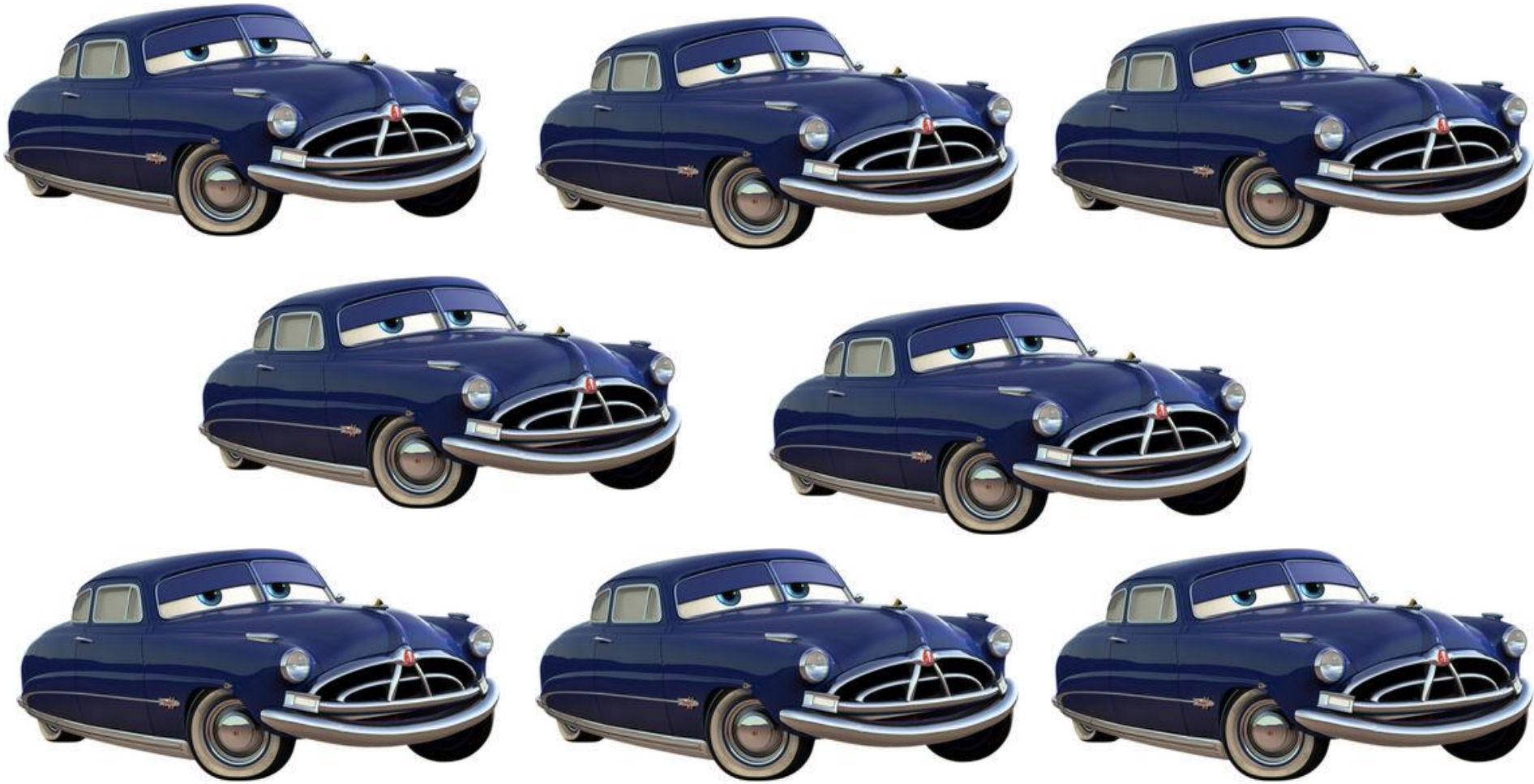

8 9 7

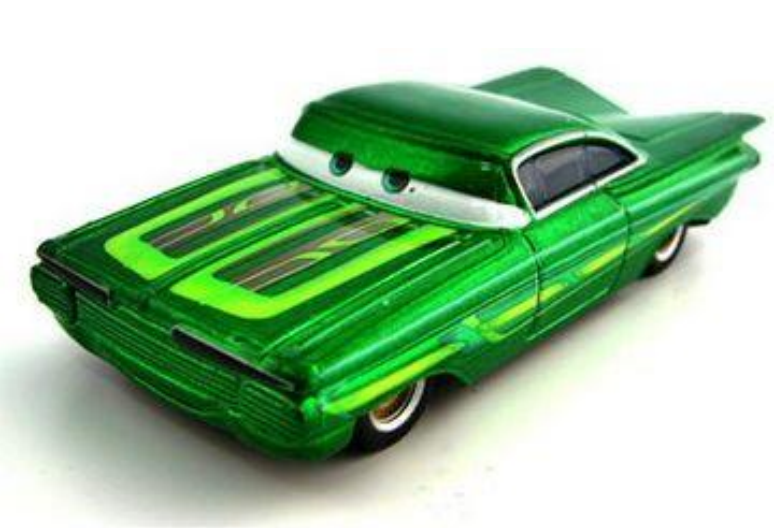

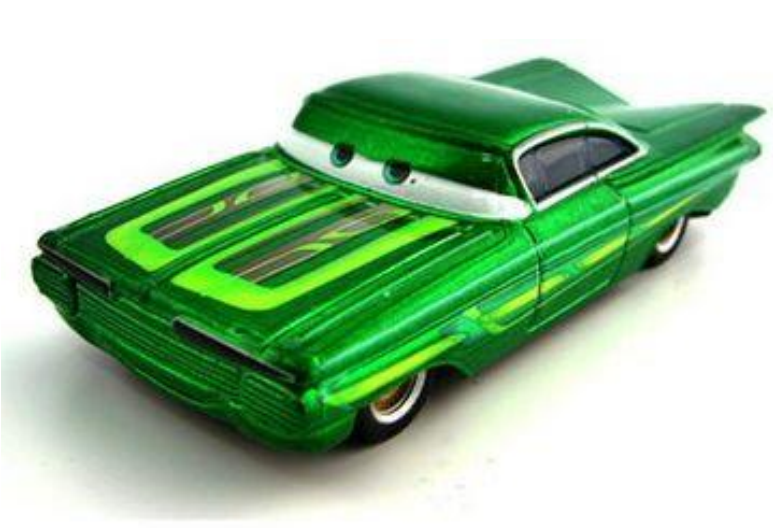

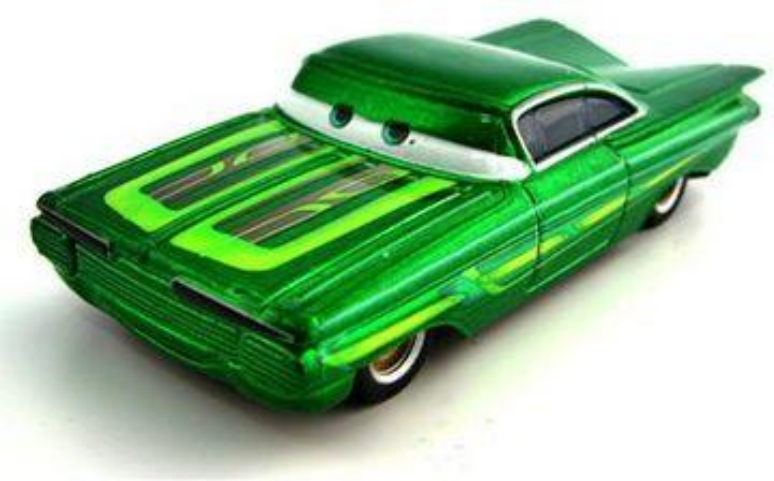

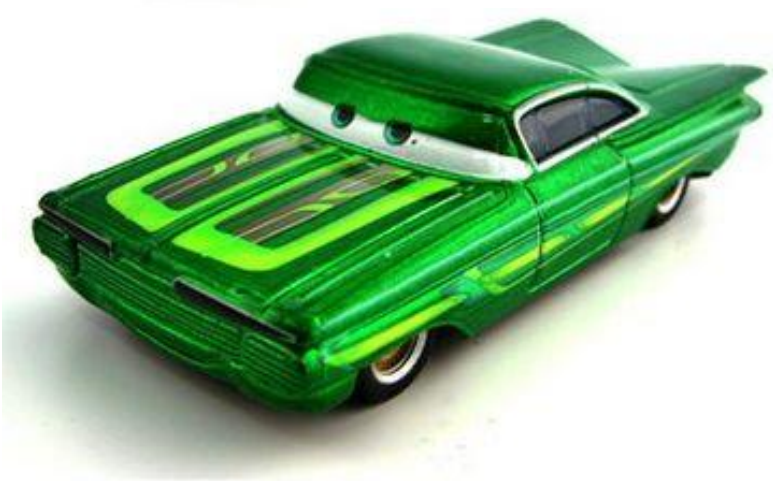

3 4 6

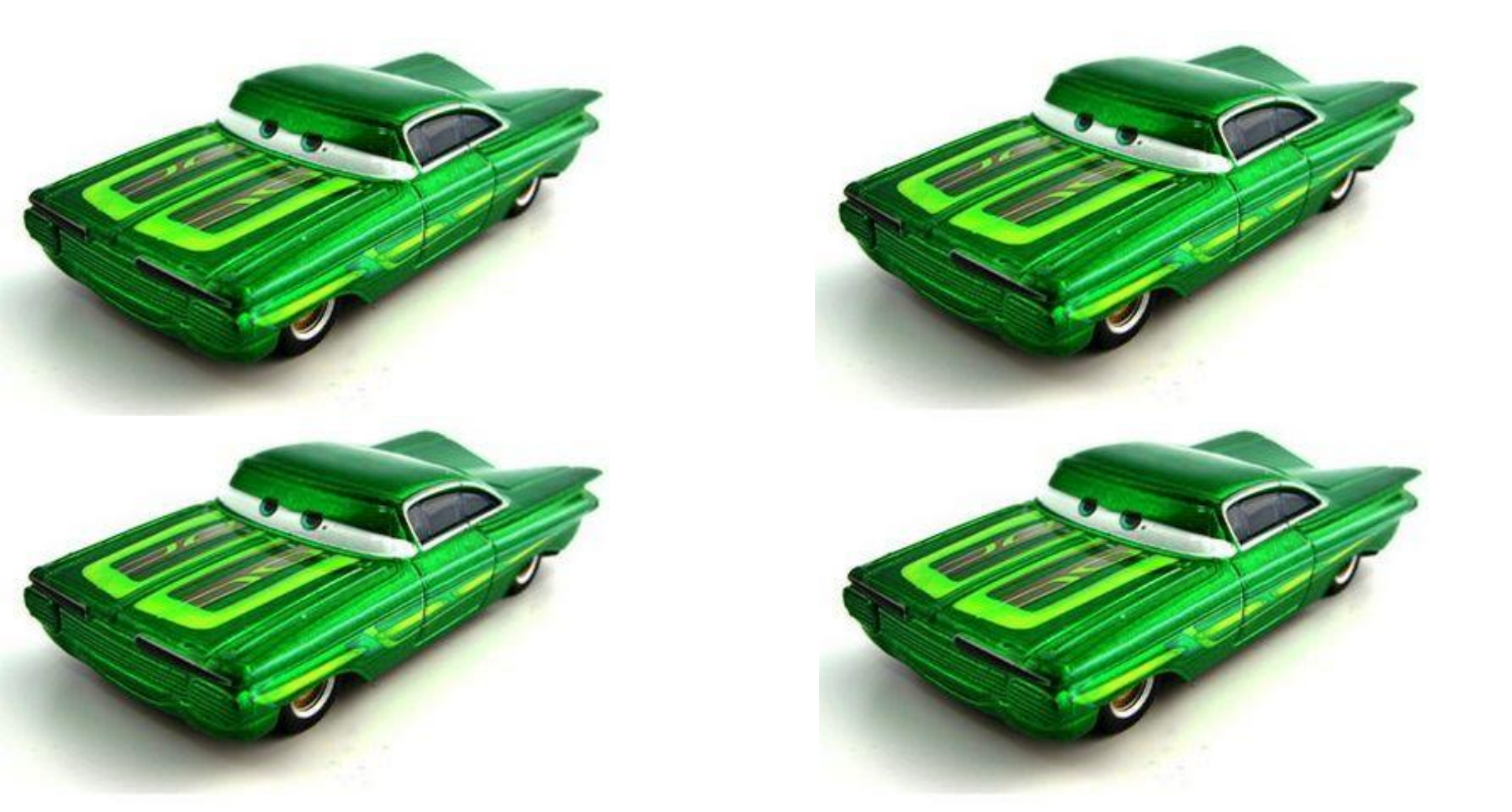

3 4 6

1 2 0

1 2 0

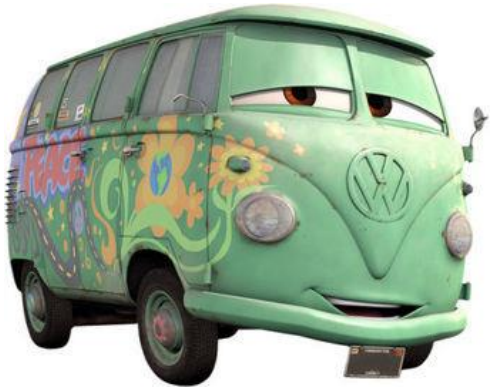
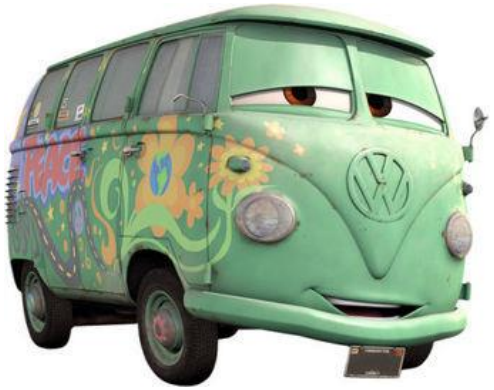
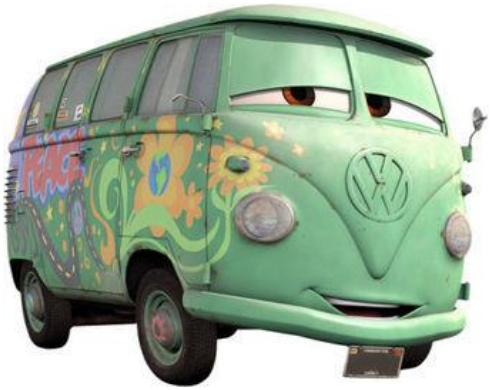
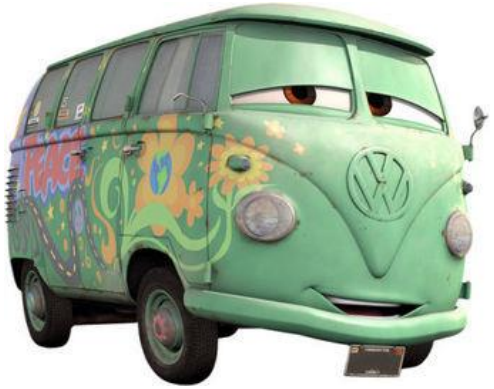
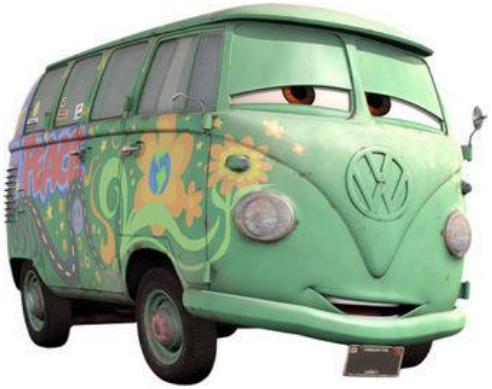
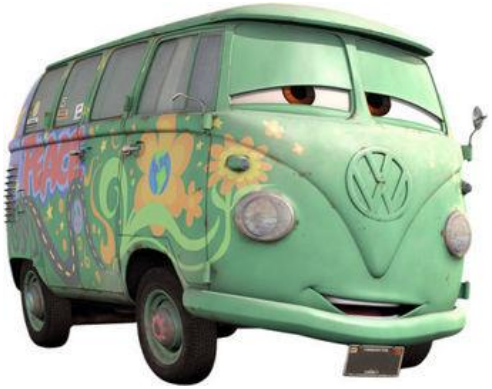

6 7 8

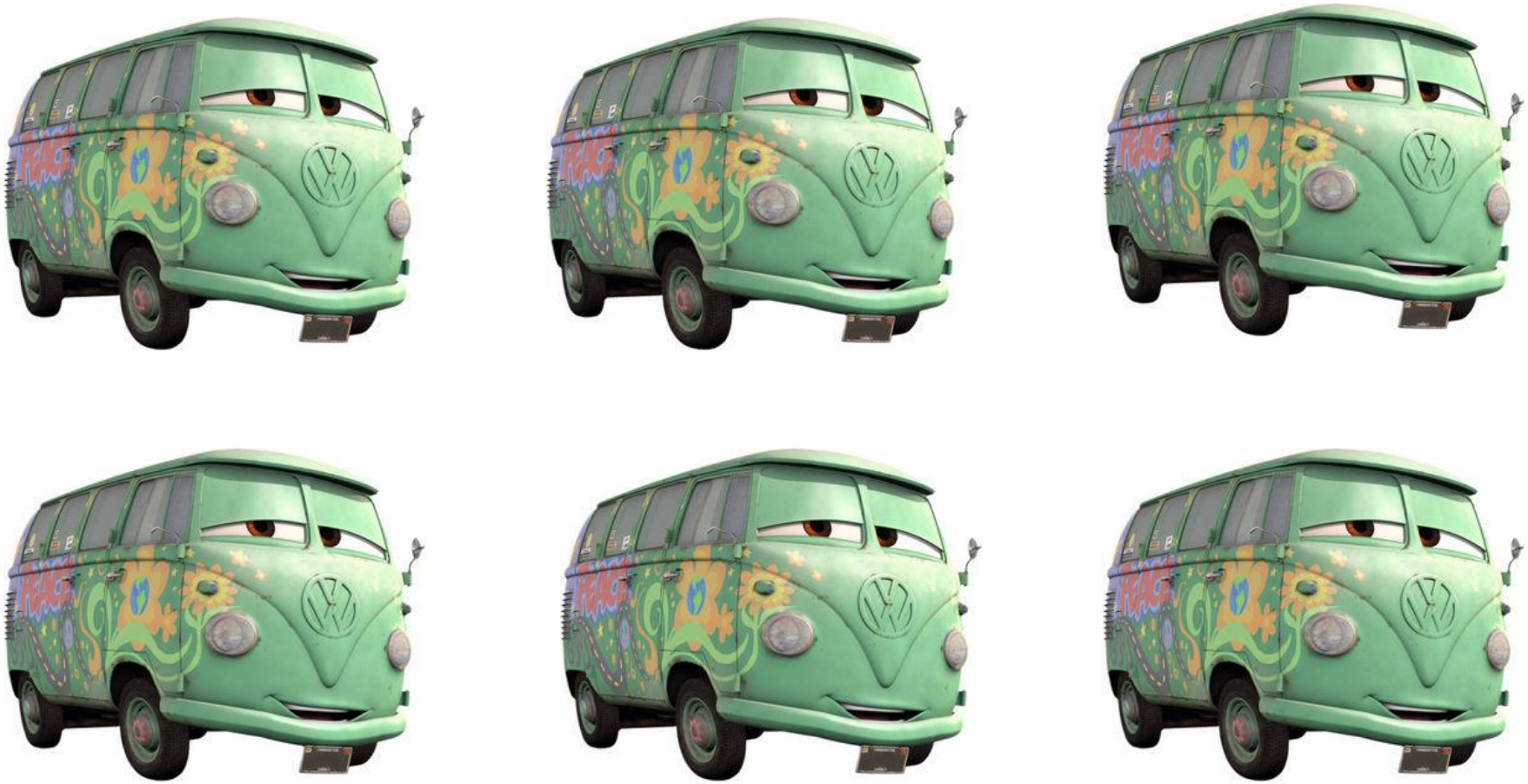

6 7 8

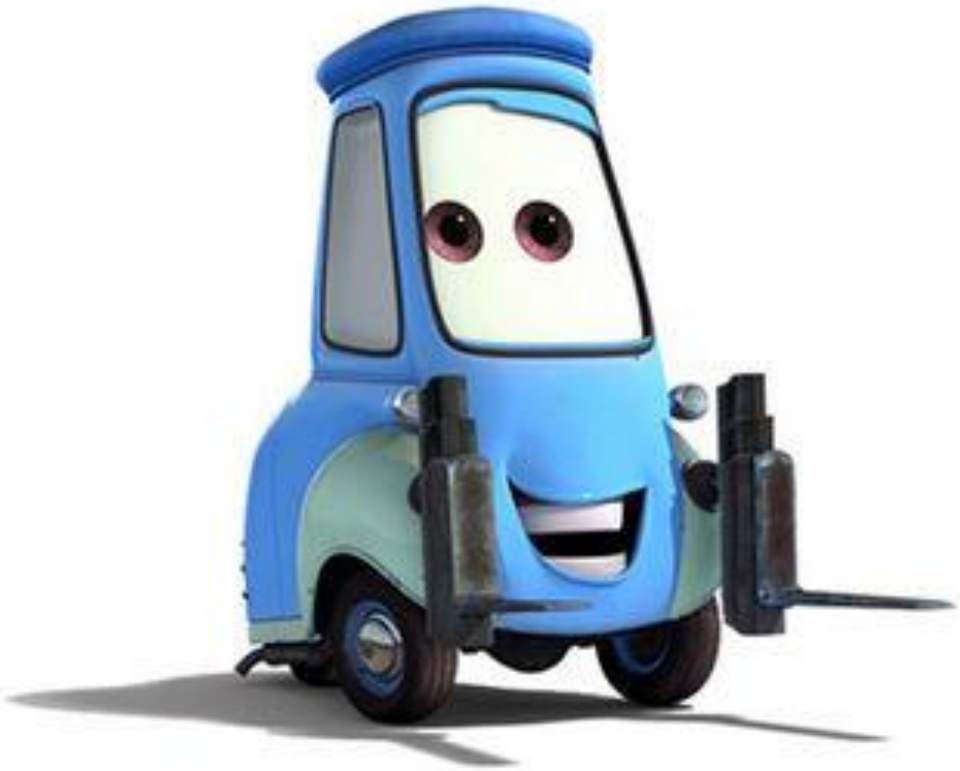

2 0 1

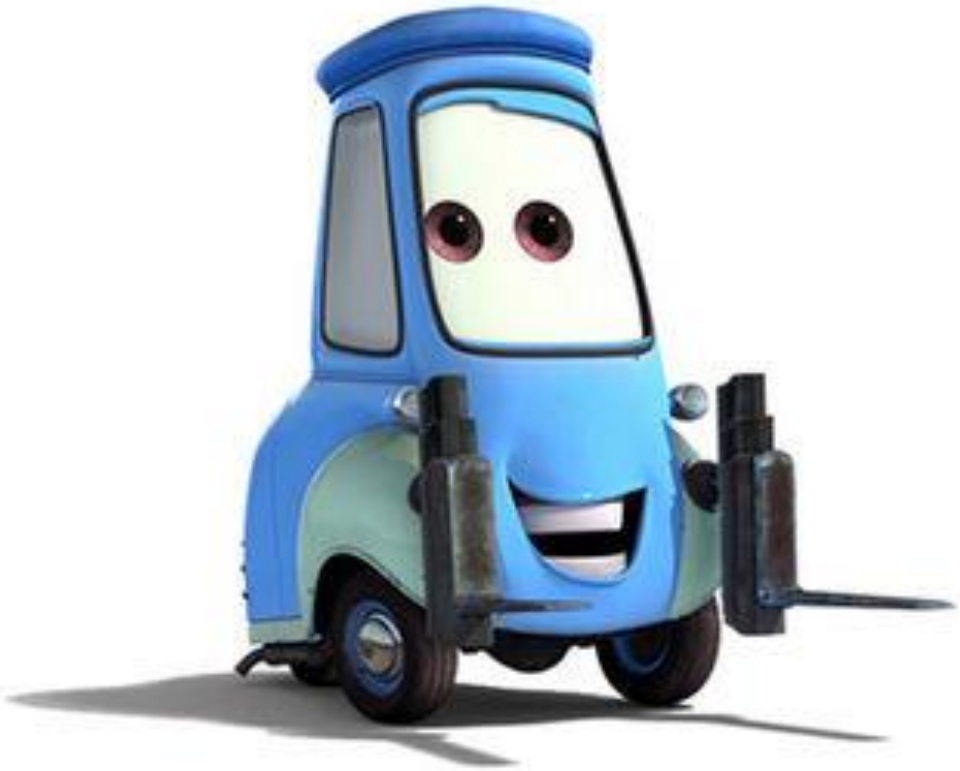

2 0 1

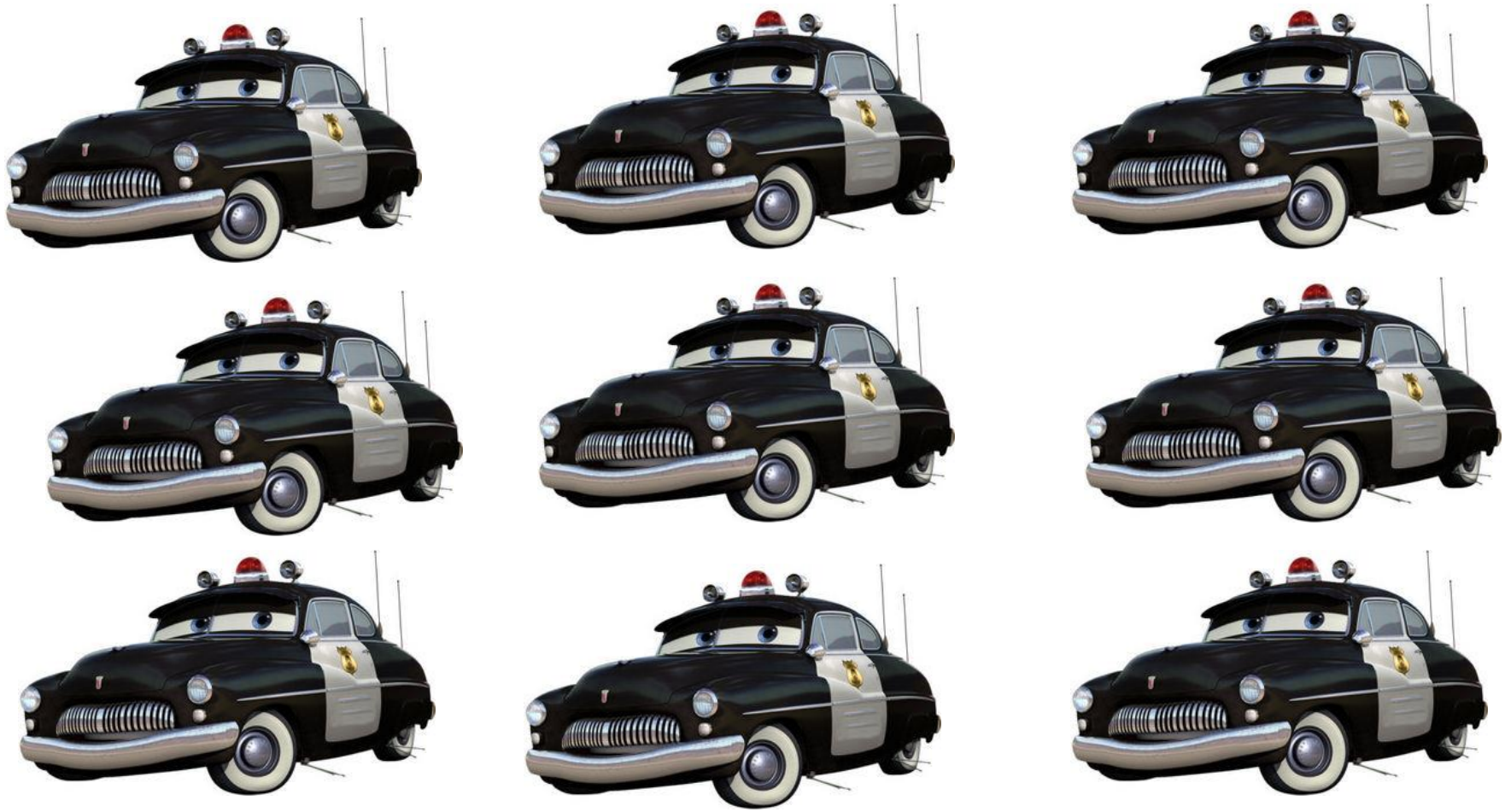

10 7 9

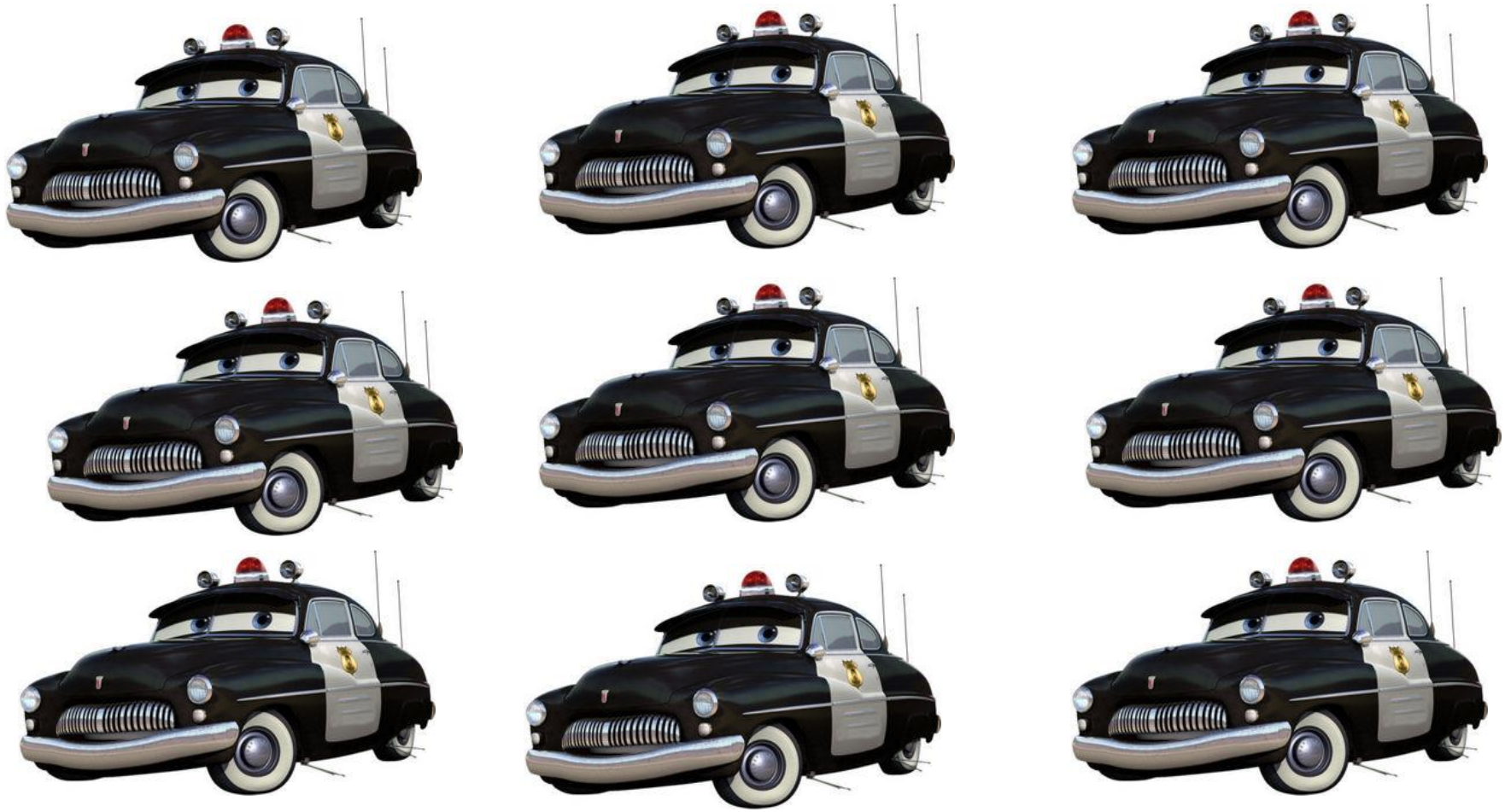

10 7 9

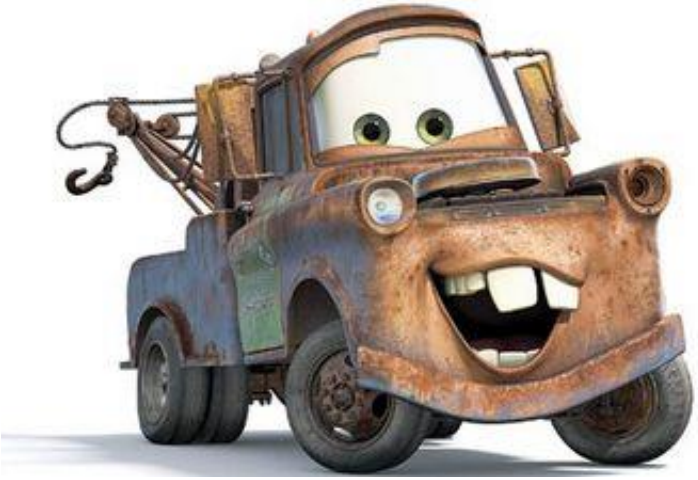

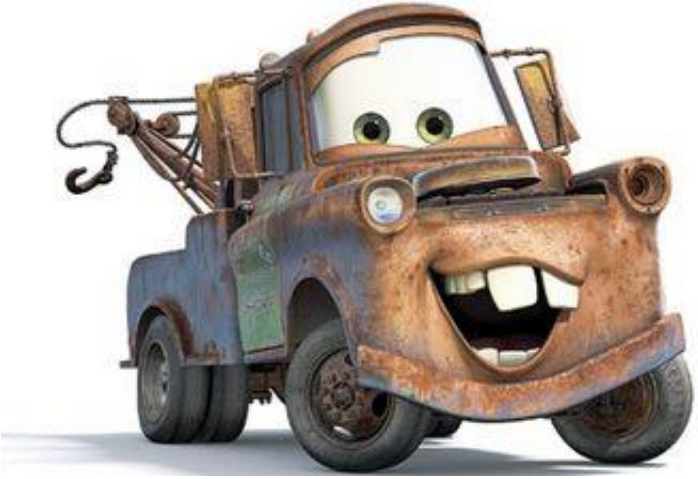

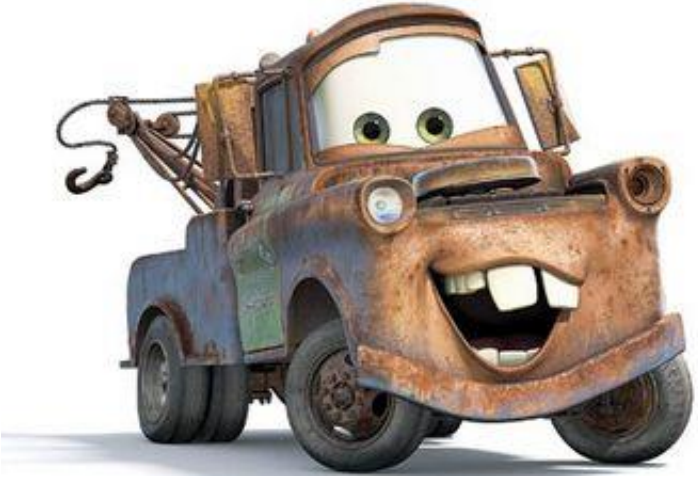

3 4 1

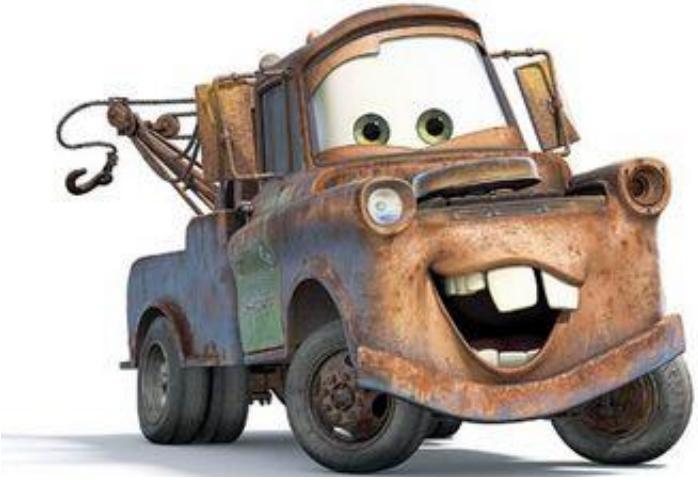

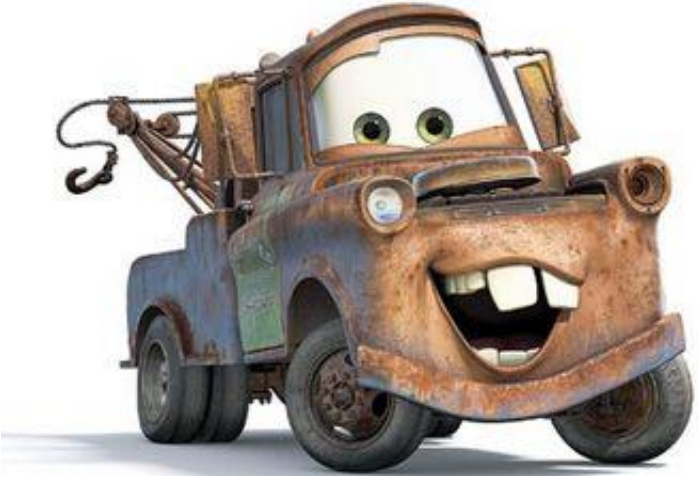

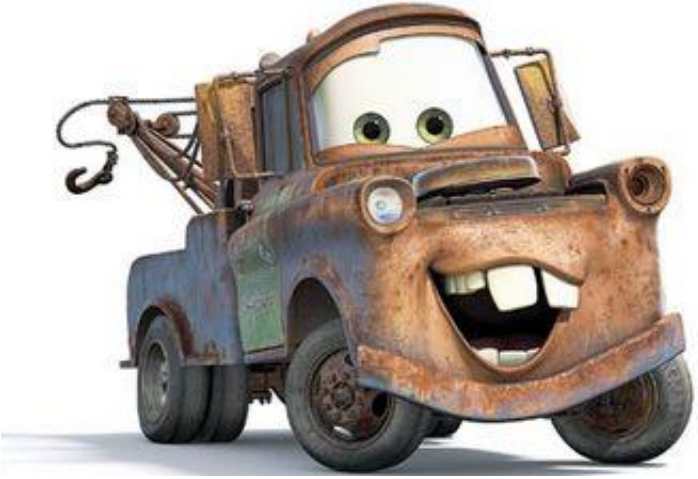

3 4 1

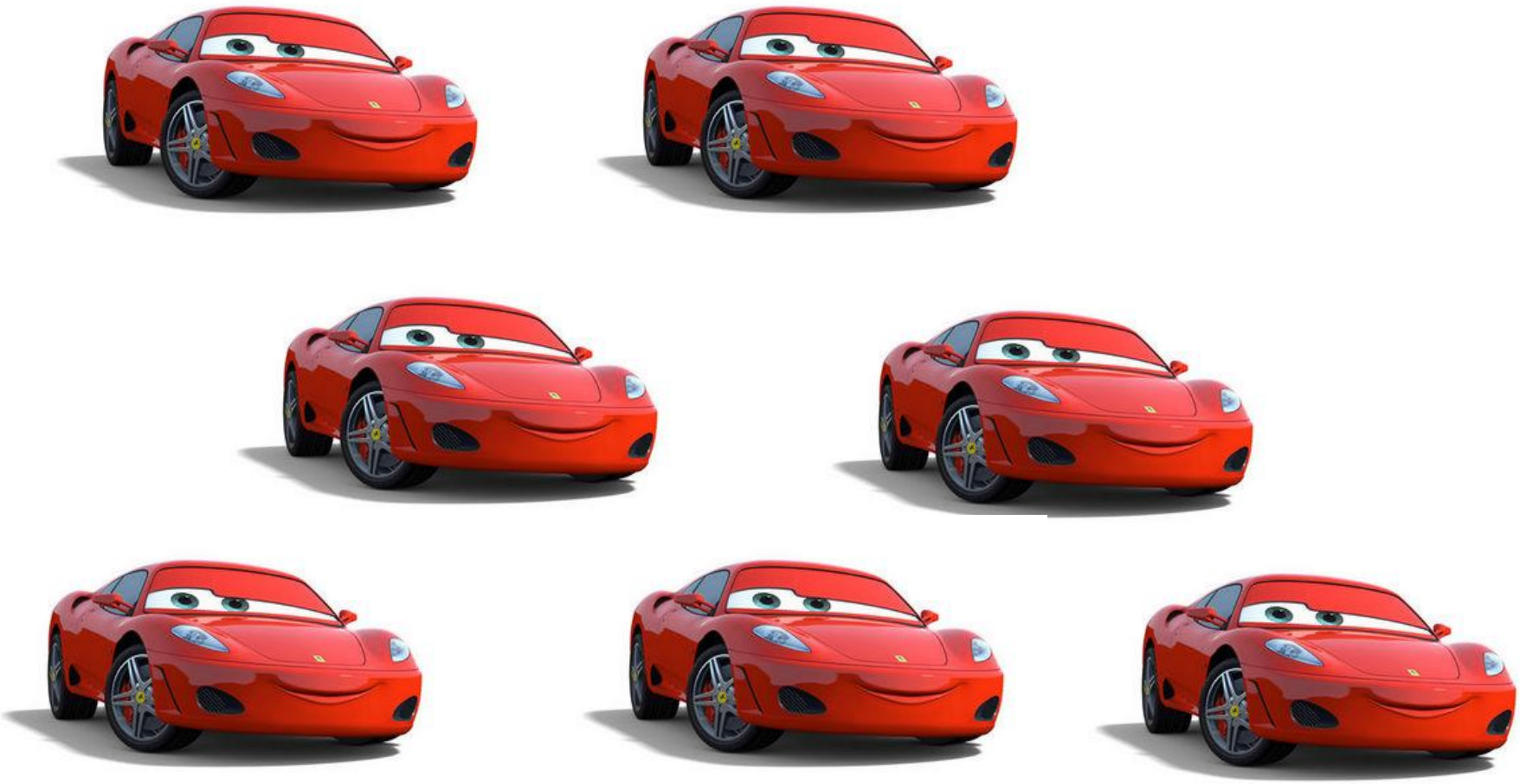

7 6 4

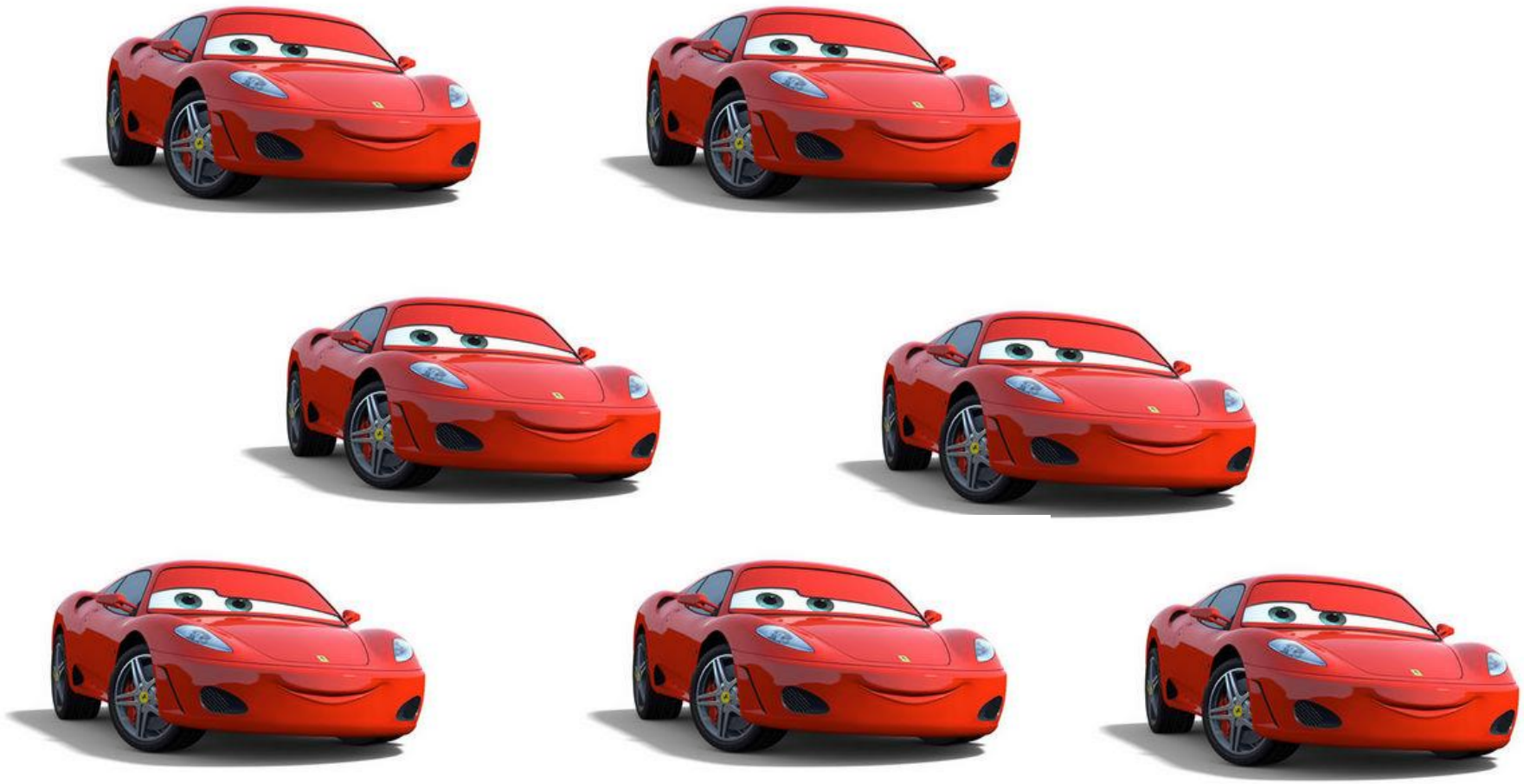

7 6 4

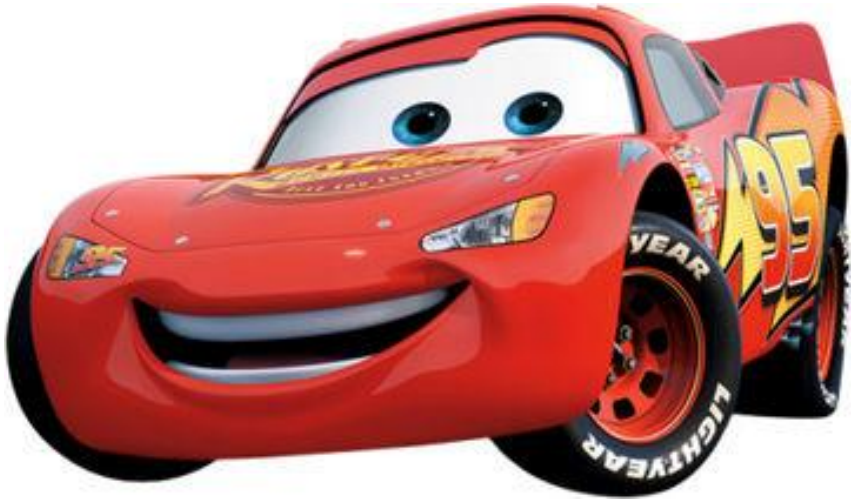

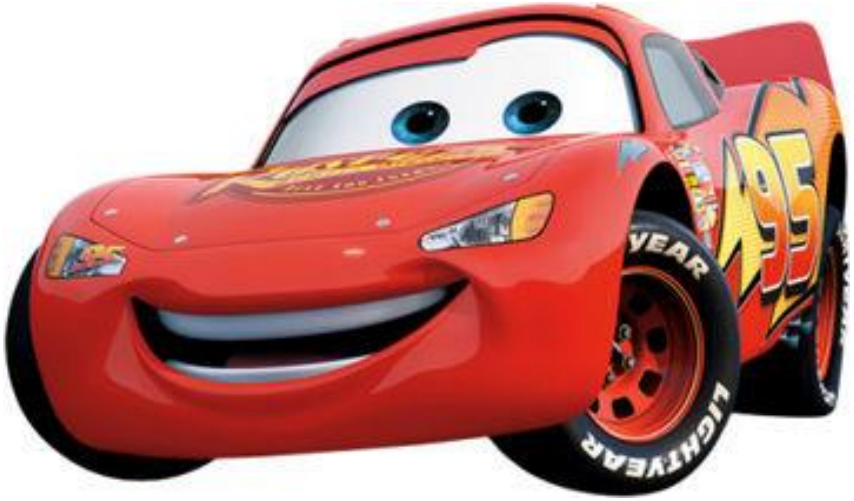

2 4 6

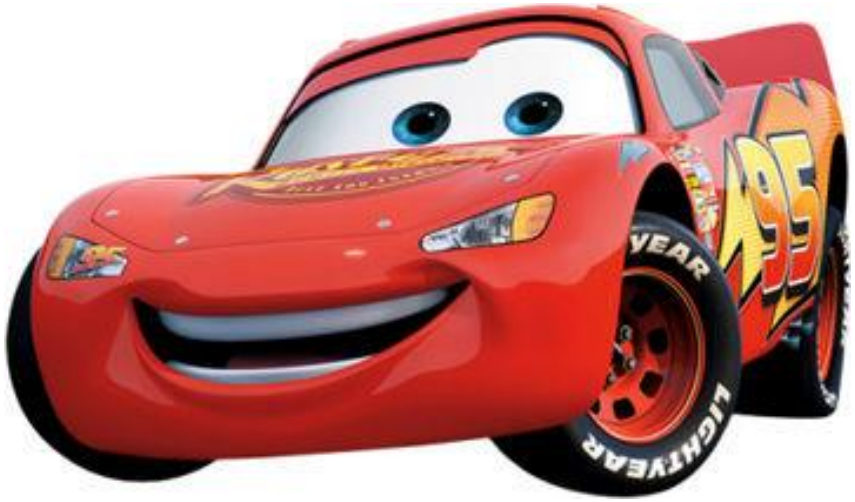

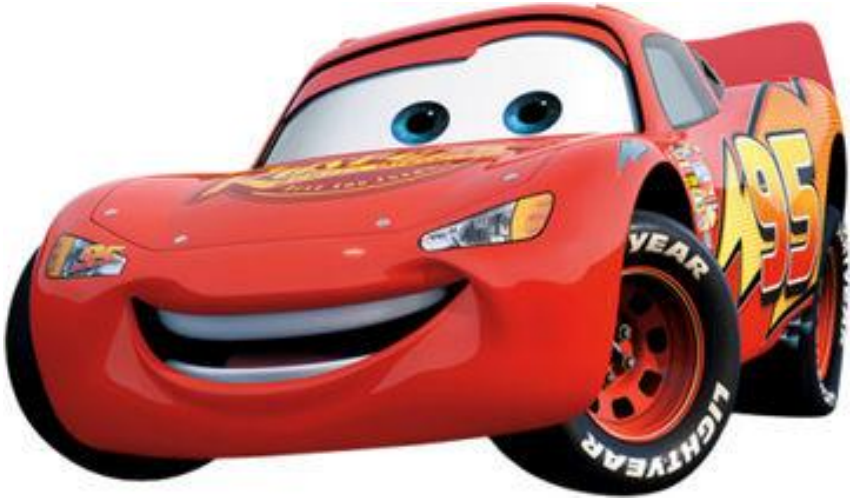

2 4 6

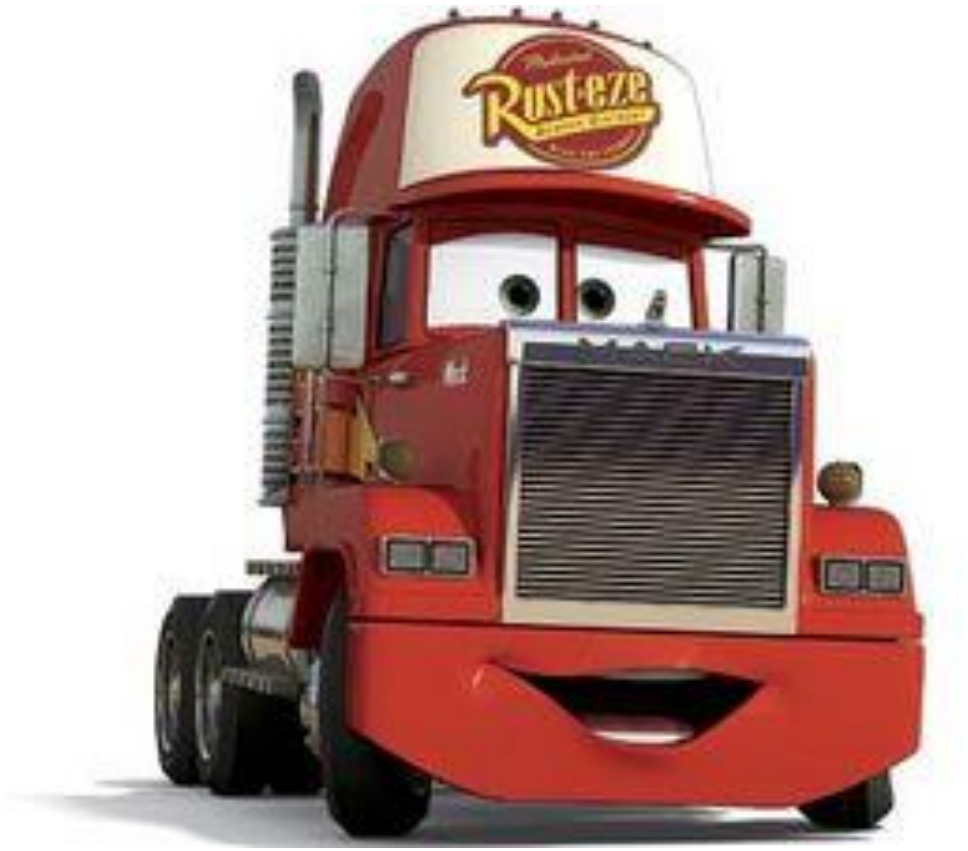

1 2 0

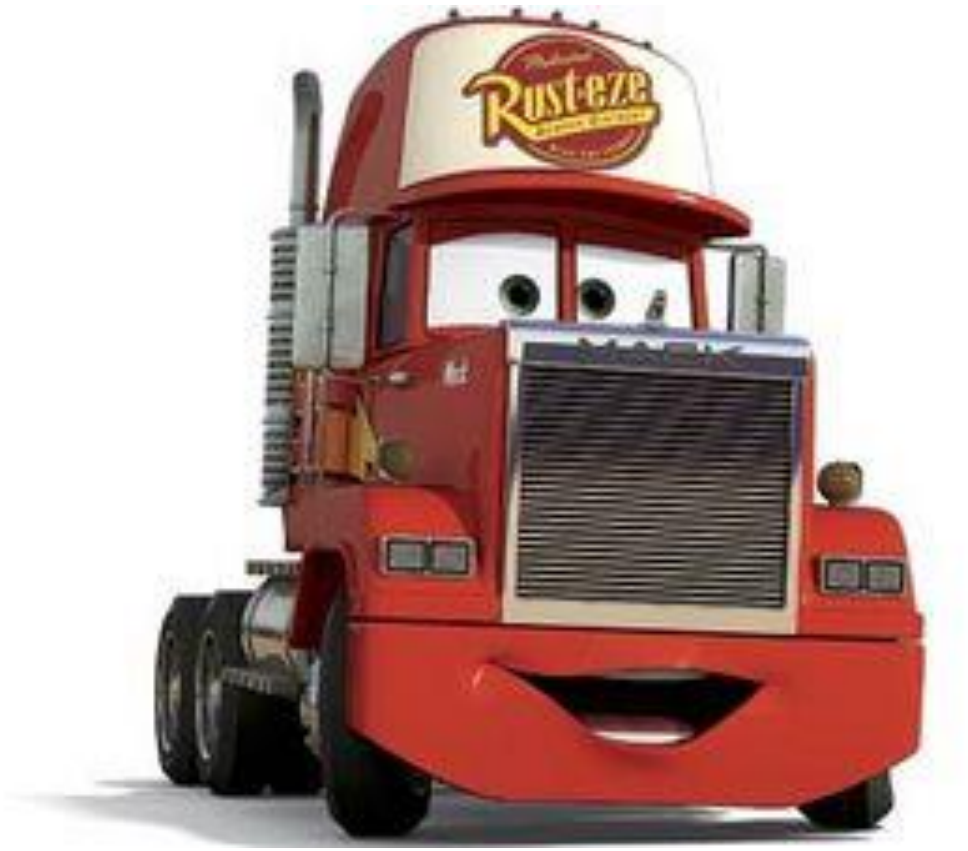

1 2 0

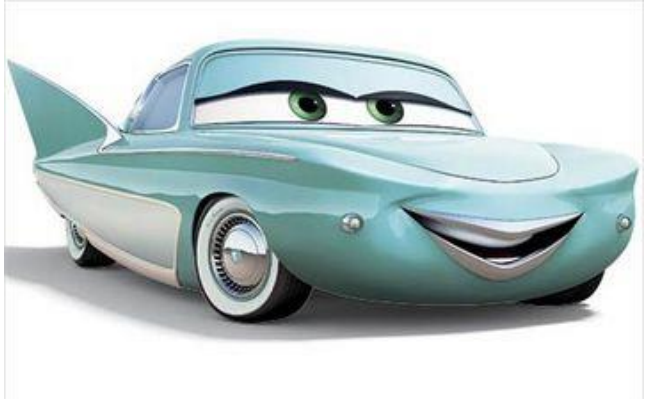

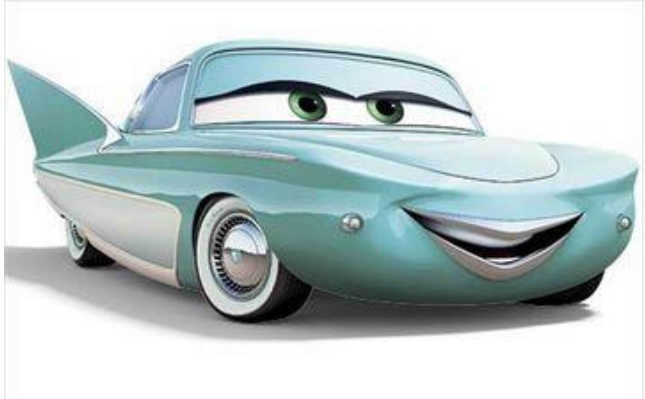

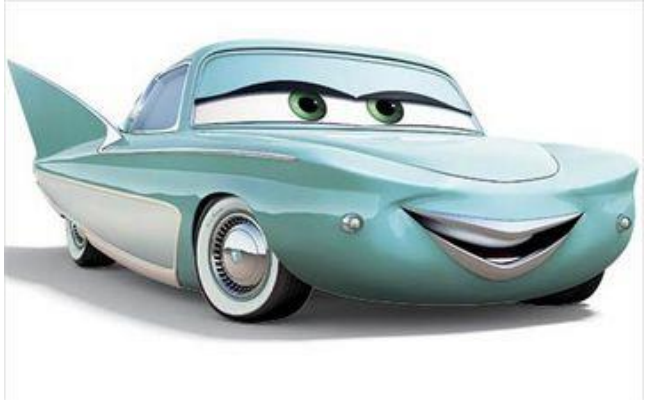

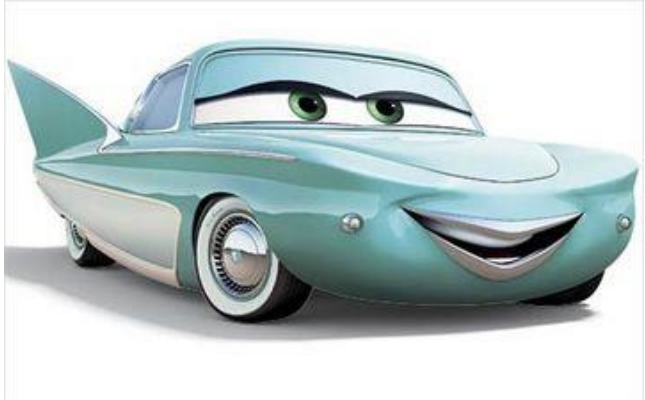

2 4 6

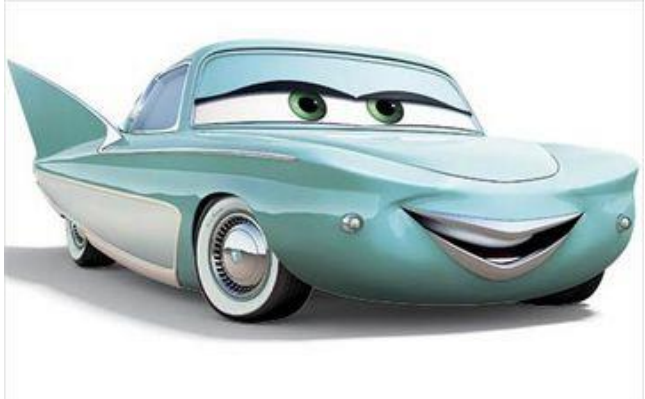

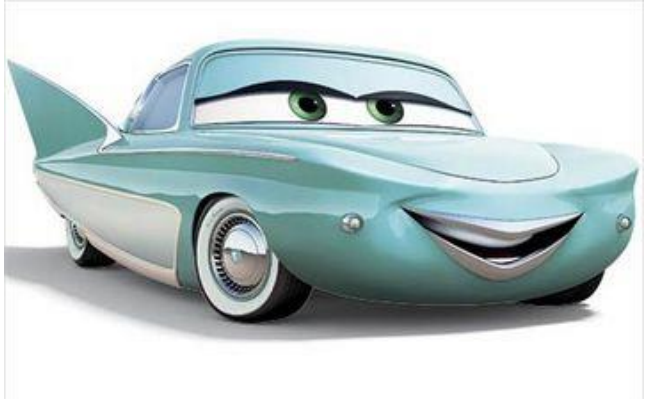

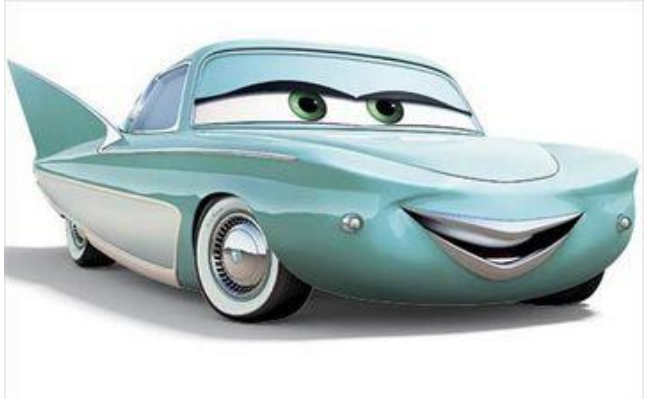

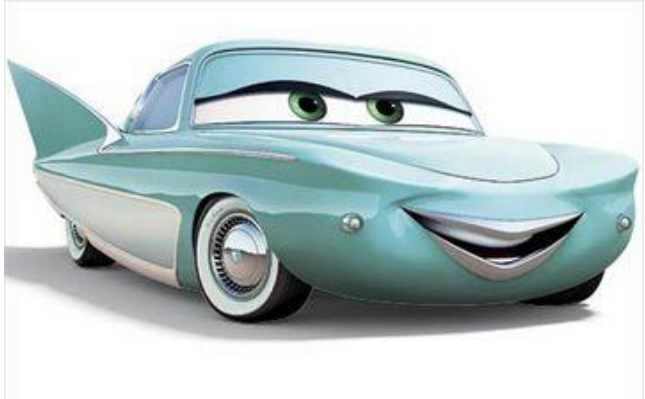

2 4 6

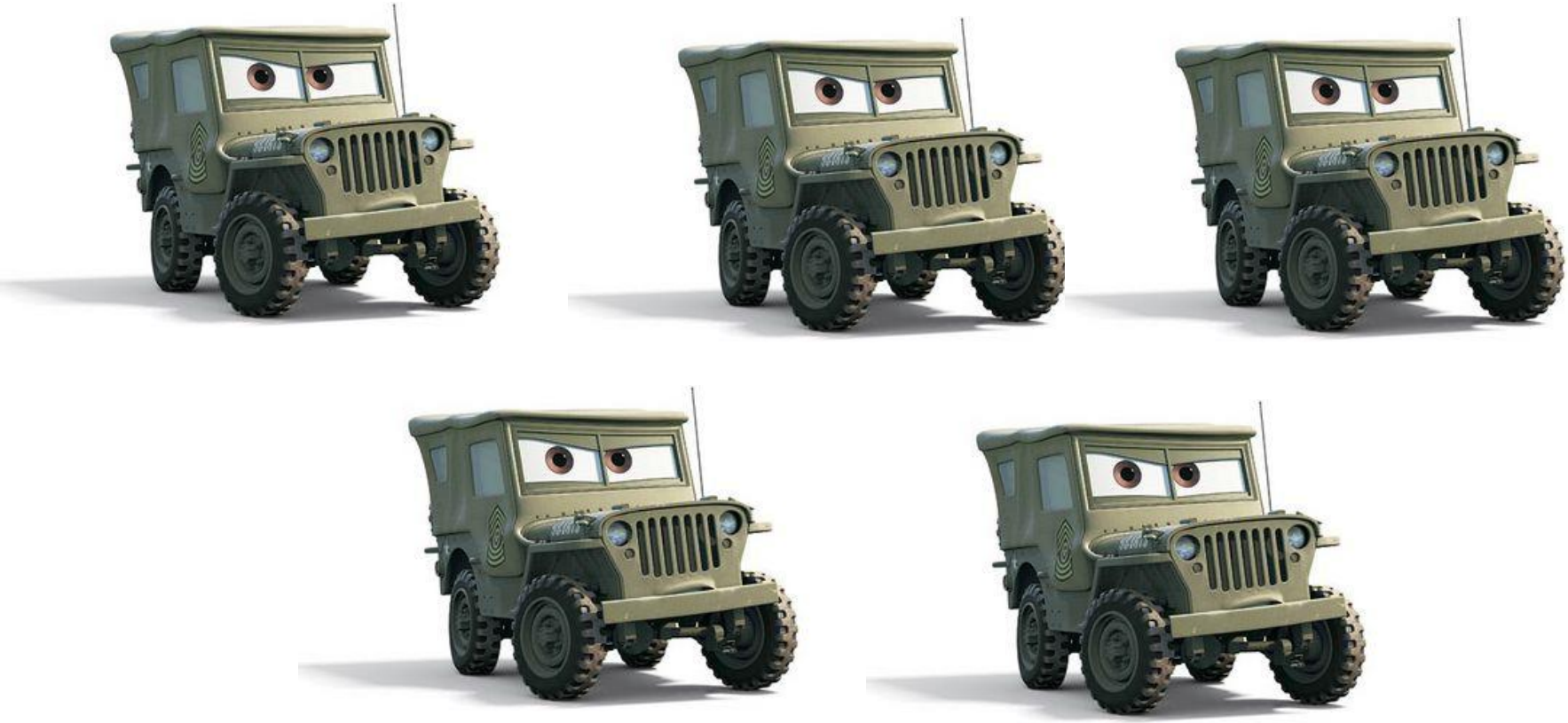

3 4 5

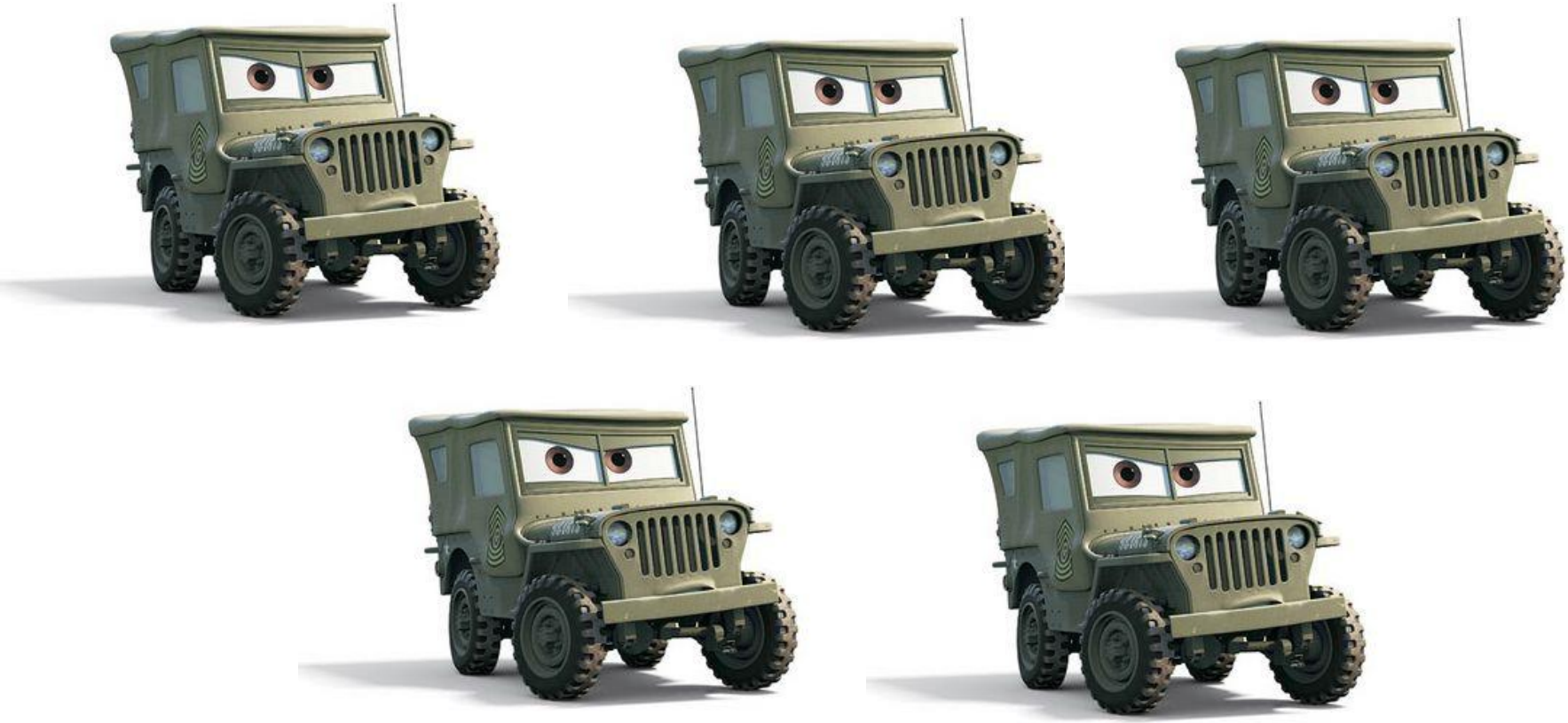

3 4 5

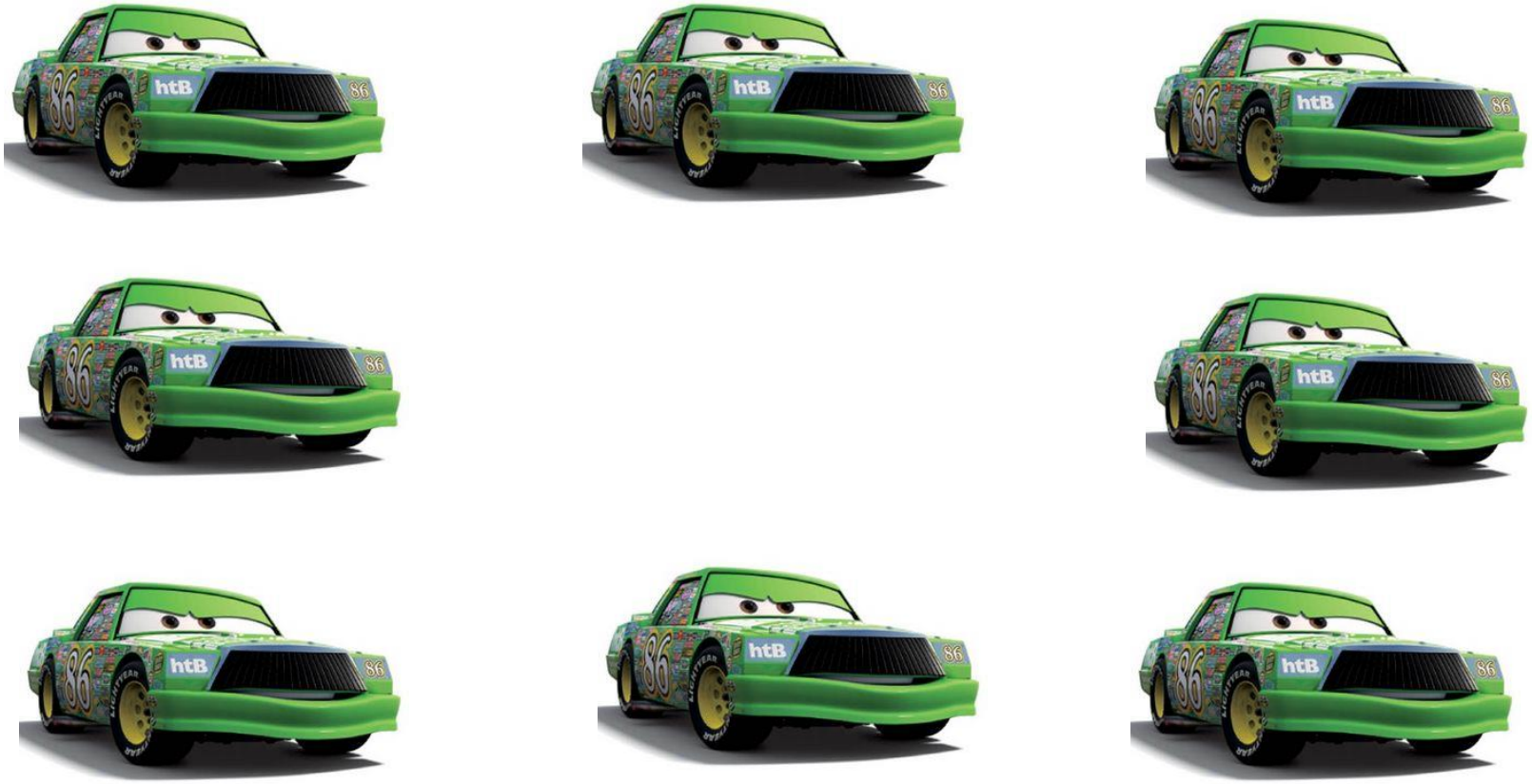

6 8 7

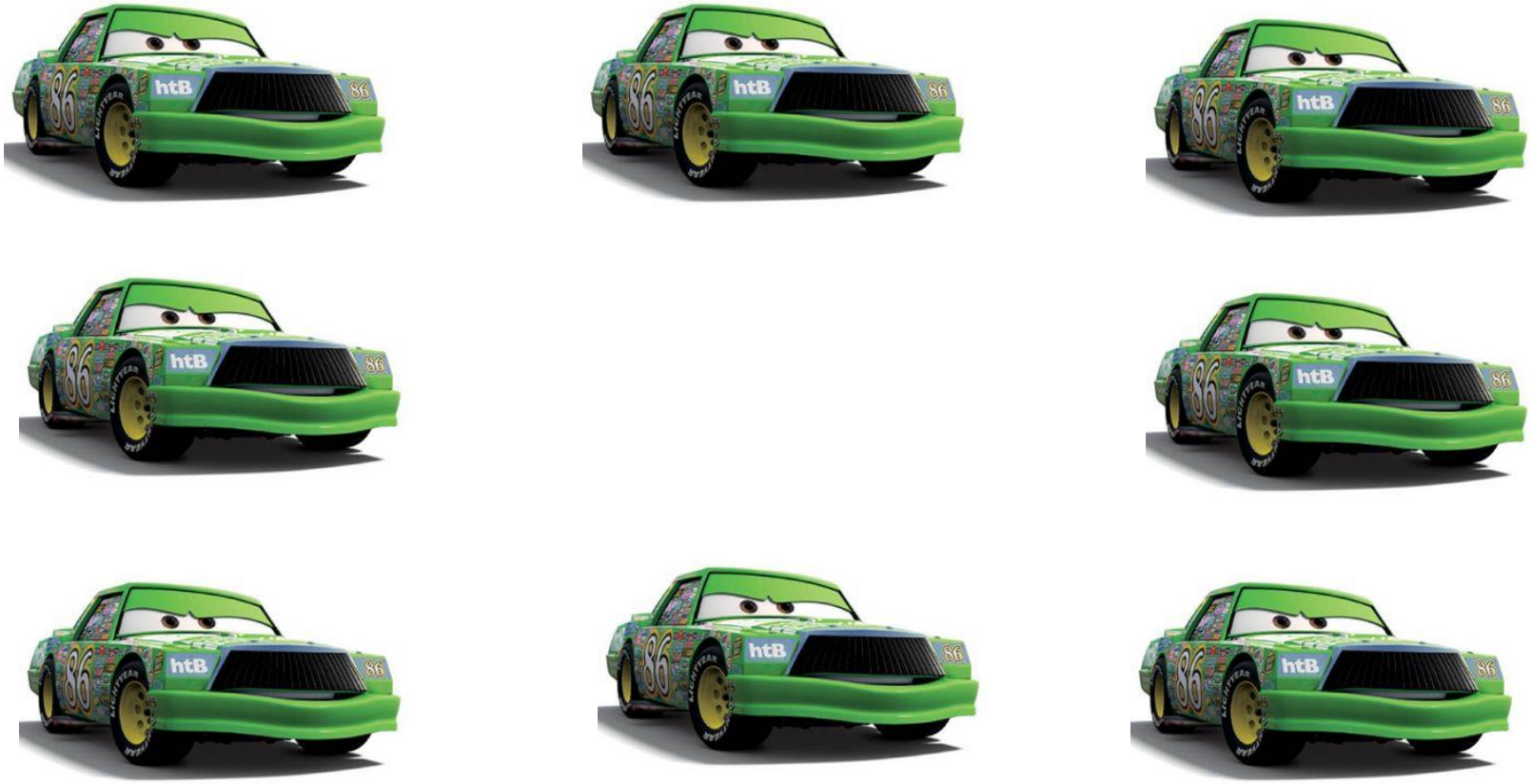

6 8 7

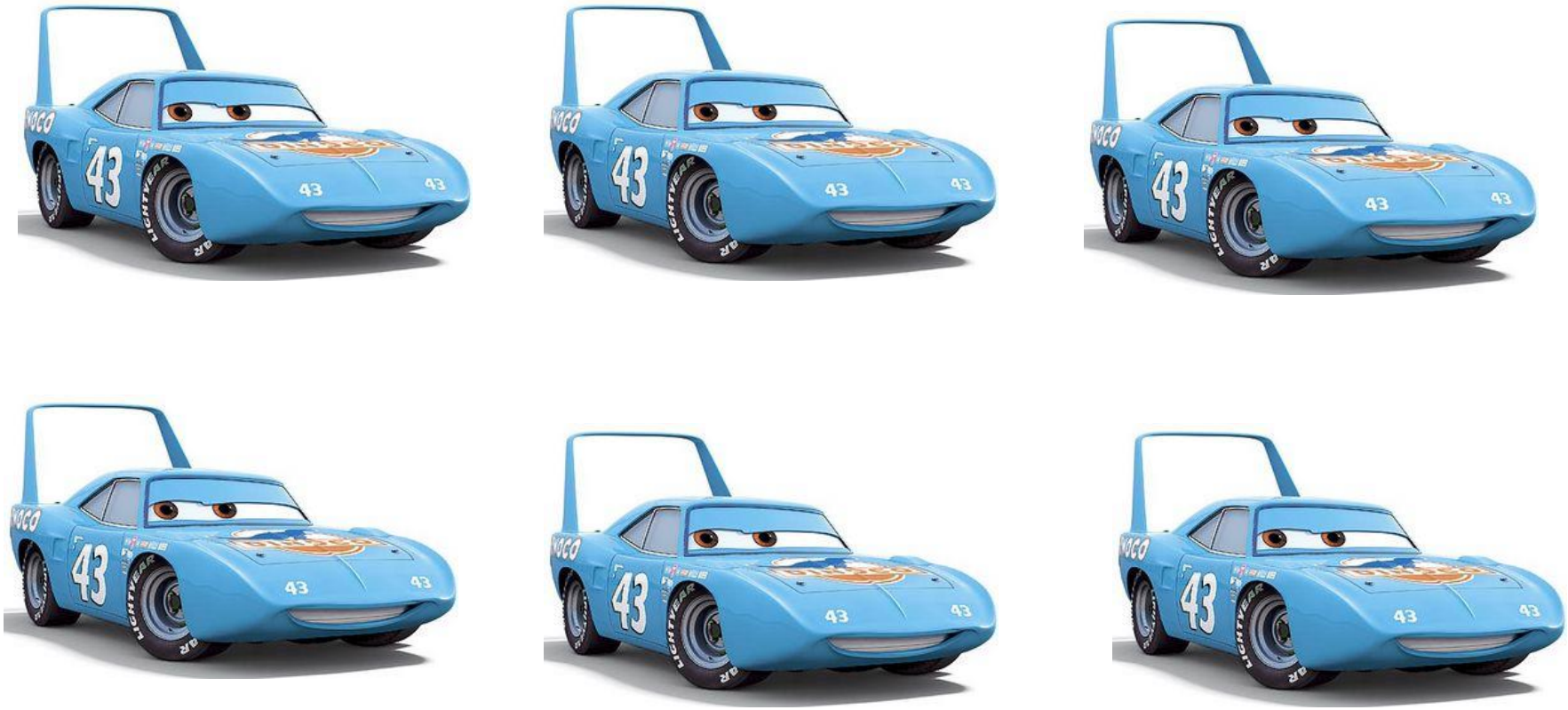

2 4 6

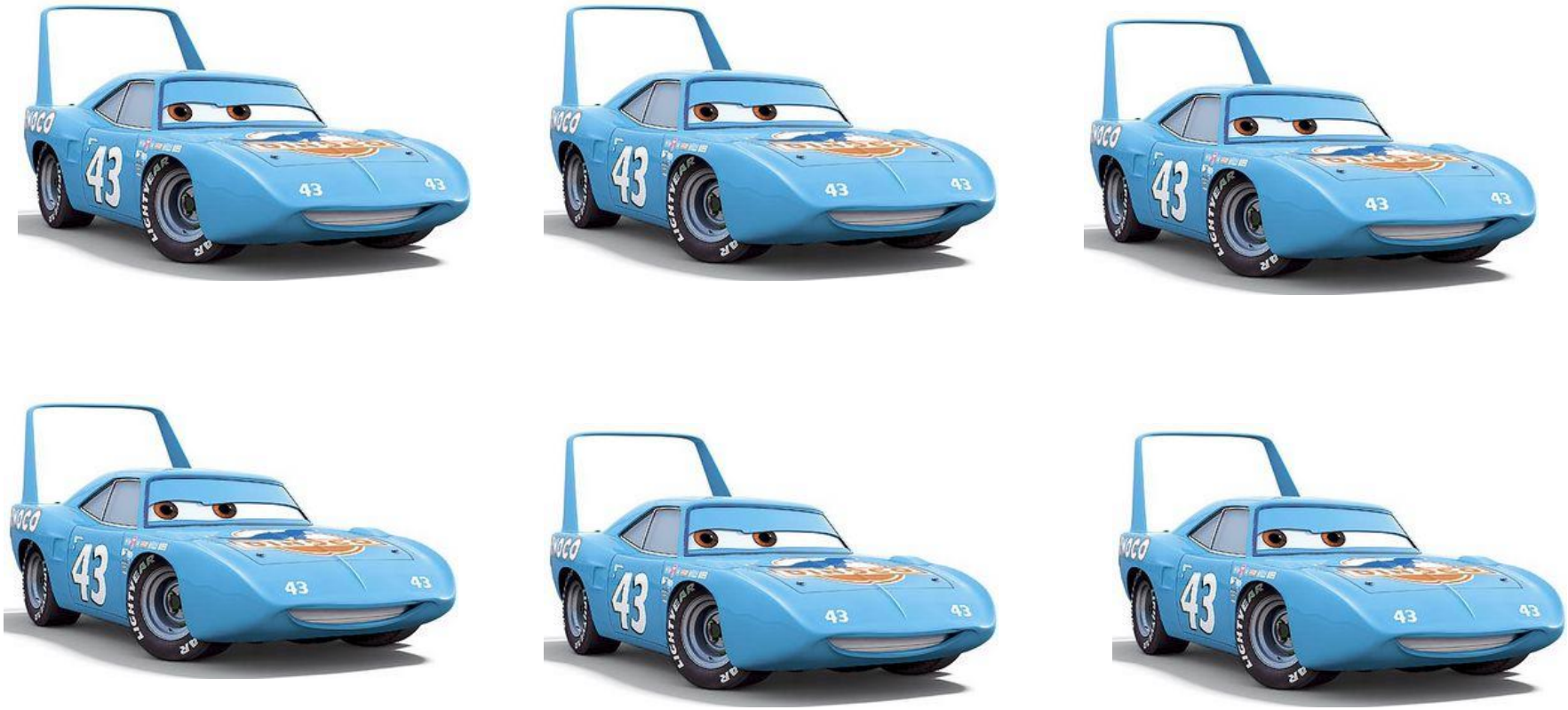

2 4 6

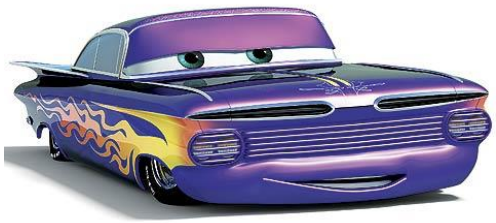
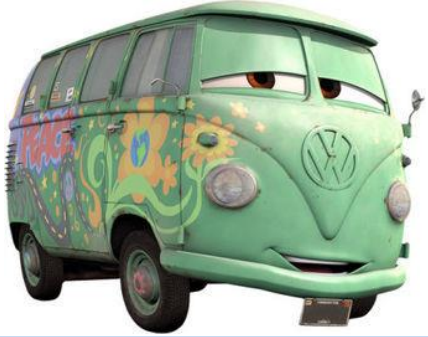
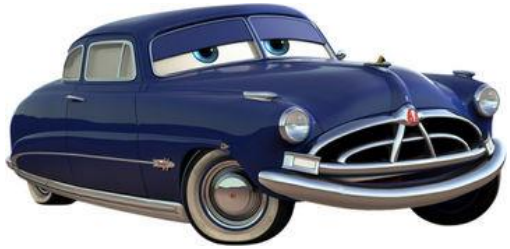

The End

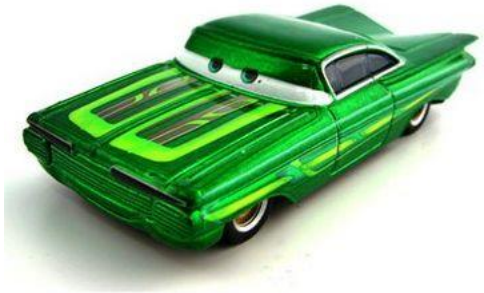
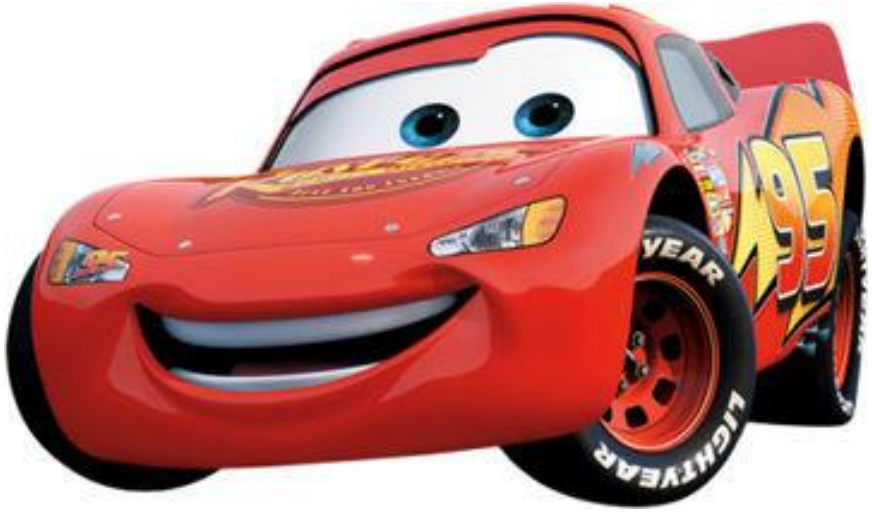

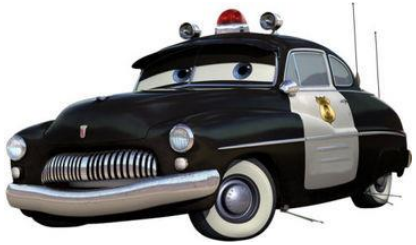
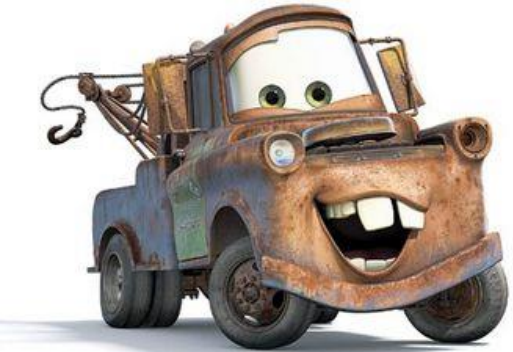

Presentation created by Marie @ thehomeschooldaily.com

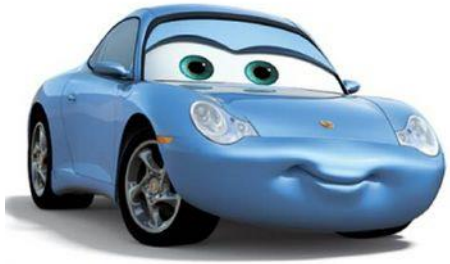